7. SUBJECT DETAILS

7.4 VLSI DESIGN

7.4.1 Objective and Relevance

7.4.2 Scope

7.4.3 Prerequisites

7.4.4 Syllabus

i. JNTU

ii. GATE

iii. IES

7.4.5 Suggested Books

7.4.6 Websites

7.4.7 Experts' Details

7.4.8 Journals

7.4.9 Findings and Development

7.4.10 Session Plan

7.4.11 Student Seminar Topics

7.4.12 Question Bank

i. JNTU

ii. GATE

iii. IES

7.4.13 Unit wise Assignment Questions

7.4.1 OBJECTIVES AND RELEVANCE

The objective of this subject is to get clear concepts on electrical behavior of NMOS, PMOS, CMOS, BiCMOS circuits and their fabrication Procedures. In addition, concepts of VLSI design flow of digital systems and various tools used for VLSI circuit design are discussed.

The area, power and cost aspects have made silicon, the popular semiconductor material used in fabrication technology for electronics in a very wide range of applications.

7.4.2 SCOPE

Growing technological requirements and the wider spread acceptance of sophisticated electronic devices have created an unprecedented demand for large scale complex integrated circuits. The goal of the course is to introduce basic electrical principles needed by the integrated circuit designer and to discuss engineer ing trade-offs and practical considerations that are necessary for the student to make the transition from the class room to the industry as an VLSI circuit designer. The ultimate goal of the circuit designer is to get efficiently designed physical piece of silicon that satisfies the original specifications.

7.4.3 PREREQUISITE

Familiarity with electrical behaviour of electronic devices and circuits. The modeling of digital systems and their design concepts is required.

7.4.4.1 SYLLABUS - JNTU

UNIT - I
OBJECTIVE
student will have clear understanding of fabrication process of MOS, CMOS, Bi-CMOS Transistors, active resistors and capacitors.

SYLLABUS
INTRODUCTION: Introduction to IC Technology - MOS, PMOS, NMOS, CMOS & BiCMOS technologies- Oxidation, Lithography, Diffusion, Ion implantation, Metallization, Encapsulation, Probe testing, Integrated Resistors and Capacitors

UNIT - II
OBJECTIVE
To understand the electrical properties of MOS circuits and to calculate the drain currents in saturation and in pinchoff regions.

SYLLABUS
BASIC ELECTRICAL PROPERTIES: Basic Electrical Properties of MOS and BiCMOS Circuits: Ids-Vds relationships, MOS transistor threshold Voltage, gm, gds, figure of merit *w*o; Pass transistor, NMOS Inverter, Various pull ups, CMOS Inverter analysis and design, Bi-CMOS Inverters.

UNIT - III
OBJECTIVE
Upon on the completion of this unit the student will learn design rules, layout diagram and stick diagram and will also acquaint with knowledge on electrical constraint while designing.

VLSI CIRCUIT DESIGN PROCESSES: VLSI Design Flow, MOS Layers, Stick Diagrams, Design Rules and Layout, 2µm CMOS Design rules for wires, Contacts and Transistors Layout Diagrams for NMOS and CMOS Inverters and Gates, Scaling of MOS circuits, Limitations of Scaling.

UNIT - IV
OBJECTIVE
At the end of this unit student will understand the concept of parasitic resistance, capacitance and thus propagation delay of gate level circuits.

SYLLABUS
GATE LEVEL DESIGN: Logic Gates and Other complex gates, Switch logic, Alternate gate circuits, Basic circuit concepts, Sheet Resistance RS and its concept to MOS, Area Capacitance Units, Calculations - Delays, Driving large Capacitive Loads, Wiring Capacitances, Fan-in and fan-out, Choice of layers

UNIT - V
OBJECTIVE
Subsystem design used in VLSI integrated circuits is discussed for adders, multipliers, shifters, ALUs, parity generators, comparators and so on .

SYLLABUS
DATA PATH SUBSYSTEM DESIGN: Subsystem Design, Shifters, Adders, ALUs, Multipliers, Parity generators, Comparators, Zero/One Detectors, Counters, High Density Memory Elements

UNIT - VI
OBJECTIVE
Students will learn about Array Subsystems used in sequential circuit designs i.e SRAM, DRAM, CAM & ROM.

SYLLABUS
ARRAY SUBSYSTEMS: SRAM, DRAM, ROM, Serial Access Memories, Content addressable memory

UNIT - VII
OBJECTIVE
The architectural details of FPGAs and CPLDs is discussed and procedural steps to develop semiconductor ICs like full custom, semicustom and programmable ICS.

SYLLABUS
SEMICONDUCTOR INTEGRATED CIRCUIT DESIGN: PLAs, FPGAs, CPLDs, Standard Cells, Programmable Array Logic, Design Approach, Parameters influencing low power design

UNIT - VIII
OBJECTIVE
At the end of this unit student would have learnt about the principle of design validation and Testing of VLSI Circuits.Testing procedures at different levels like chip and system level is handled in this unit.

SYLLABUS
CMOS TESTING: CMOS Testing, Need for testing, Test Principles, Design Strategies for test, Chip level Test Techniques, System-level Test Techniques, Layout Design for improved Testability.

7.4.4.2 SYLLABUS -GATE

UNIT - I

Device technology, Integrated circuits fabrication process, oxidation, diffusion, ion implantation, Photolithography, n-tub, p-tub and twin-tub CMOS process

UNIT – II III, IV, V, VI, VII and VIII

Not applicable

7.4.4.3 SYLLABUS-IES

Not applicable

7.4.5. SUGGESTED BOOKS

TEXTBOOKS :

T1. Essentials of VLSI circuits and systems - Kamran Eshraghian, Eshraghian Dougles and A.Pucknell, PHI, 2005 Edition.

T2. VLSI Designing K. Lal Kishore, VSV Prabhakar IK International, 2009.

T3. CMOS VLSI Design, A circuits system perspective Neil H E Weste David Harris Ayan Banergye pearson 2009.

REFERENCES :

R1. CMOS Logic Circuit Design, John P. Uyemura, Springer 2007.

R2. Modern VLSI Design - Wayne Wolf, Pearson Education, 3rd Edition, 1997.

R3. Principles of CMOS VLSI Design - Weste and Eshraghian, Pearson Education, 1999.

R4. Introduction to VLSI Mead & Convey, BS Publications, 2010.

R5. VLSI Design, M. Micheal Vai CRC Press 2009.

R6. Digital Design Principles and Practices, John F. Wakerly, 3rd ed., PHI/Pearson Education Asia, 2005.

7.4.6 WEBSITES

1. www.mos.stanford.edu
2. www.cs.virginia.edu
3. www.public.asu.edu
4. www.ee.princeton.edu/~wolf/modern-vlsi
5. www.mosis.edu
6. www.vcapp.csee.usf.edu
7. www. vlsi.com
8. www.vlsi-india.net
9. www.electronics-tutorials.com
10. www.semiconductors.phillips.com

7.4.7 EXPERT'S DETAILS

INTERNATIONAL

1. Dr. Gabriel Robins
   School of Engg. and Applied Science
   University of Virginia
   151, Engineers Way, P.O.Box 400740
   Charlottesville, VA 22904-4740
   email: robins@cs.Virginia.edu

2. Dr. Murali Varanasi
   Professor.
   Dept. of CSE.
   4202 E.Fowler Avenue, ENB 118
   University of south florida
   email:varanasi@csee.usf.edu

3. Dr.Kanshik roy
   Head, Nano-electronics Research Laboratory
   Purdue University
   West Lafayette, IN 47907, USA
   email: kaushik.roy.1 @purdue.edu.

NATIONAL

1. Dr. C.P . Ravi Kumar
   APDC, Texas Instruments (India) Pvt. Ltd
   Bagmane Tech Park, Opp. LRDE
   C.V. Raman Nagar
   Bangalore - 560 093
   email:ravikumar @ vlsi-india.net

2. Dr. Srinivasan.S
   Prof. and Head of the Dept.
   ESB 120
   Dept. of Electrical Engineering
   IIT Madras, Chennai - 6000036
   email: srini@ee.iitm.ac.in
3. Dr. Bhat. K.N.
   ESB 208 C
   Dept of Electrical Engg.
   IIT Madras, Chennai - 6000036
   email:knbhat@ee.iitm.ernet.in

REGIONAL

1. Dr. N.S. Murthy
   Head ECE, Dept.
   NIT. Warangal
   email:nsm@nitw.ernet.in

2. Dr. K.S.R. Krishna Prasad.
   Prof. ECE. Dept.
   NIT. Warangal
   email:krish@nitw.ernet.in

3. Mr.R.V.G. Anjaneyulu
Engr/SC-D
NRSA, Balanagar
Hyderabad

7.4.8 JOURNALS

INTERNATIONAL

1. IEEE Transactions on VLSI systems
2. Solid-state circuits Magazine IEEE
3. Electron Devices Magazine IEEE
4. Nano Technology IEEE

NATIONAL

1. IETE Journal of Research
2. Journal of VLSI Design
3. IETE Journal on Technical Review

7.4.9 FINDINGS AND DEVELOPMENTS

1. Fault Duration and Location Aware concurrent error detection(CED) Techniques with Runtime Adaptability, Yu Liu and Kaijie Wu, IEEE Transactions of VLSI systems, Vol 22,No. 3,Page No. 507, Mar 2014.
2. Low Power DSP Architecture for Wirless Sensor Nodes, C.Walravens and W.Dehaene, IEEE Transactions of VLSI systems, Vol 22,No. 2,Page No. 313, Mar 2014.
3. A Novel 4:1 Mux Design using Domino Logic, M.Vignesh & R.Naveen, Journal of VLSI Design Tools & Tech., Sep-Dec 2013,STM Journal.
4. Reconsidering High-speed Design criteria for Transmission - Gate Based Master - Slave Flip-Flops, E.Consoli, G. Palumbo, and M. Pennisi, IEEE Transactions of VLSI systems, Vol.20, No.2, February, 2012.
5. Low-Power and Area - Efficient Carry Select Adder - B. Ramkumar and H.M. Kittur, IEEE Transactions of VLSI systems, Vol.20, No.2, February 2012.

7.4.10 SESSION PLAN

S. No.	Topics in JNTU Syllabus	Modules and Sub-Modules	Lecture No.	Suggested Books	Remarks
UNIT-I: INTRODUCTION TO IC TECHNOLOGY					
1	Introduction to IC Technology	Objectives and relevance Prerequisites and suggested Books	L1		
2	MOS, PMOS, NMOS CMOS and BICMOS	Basic MOS Transistors: Enhancement mode transistor action Depletion mode transistor action	L2	T1-Ch1, T2-Ch1, R2-Ch1	GATE
		NMOS and PMOS Fabrication Process	L3	T1-Ch1, T2-Ch1, R2-Ch1	GATE
		CMOS Technology: P well and N well Process Twin Tub	L4	T1-Ch1, T2-Ch1, R2-Ch1	GATE
		Bi CMOS Technology : Comparison of IC Technologies Bi CMOS Fabrication in an N well Process	L5	T1-Ch1, T2-Ch1, T3-Ch3, R2-Ch2	GATE
3	Oxidation, Lithography	Oxidation and lithography process Lithography Techniques; Optical, Electron, X-ray Ion lithography	L6	T2-Ch1, T3-Ch3, R1-Ch2	GATE
4	Diffusion, Ion Implantation	Expitaxy Deposition Ion Implantation Diffusion			

5	Metallization, Encapsulation	Metallization over glass	L7	T2-Ch1,. T3-Ch3, R1-Ch2	GATE
6	Probe Testing, Integrated resistors and capacitors	MOS resistors MOS capacitors Cross over testing			
7	CMOS Nanotechnology	CMOS Nanotechnology	L8	T1-Ch1, T2-Ch12,	
UNIT II : Basic Electrical Properties of MOS and BiCMOS circuits					
8	I_{DS}, V_{DS} relationships	I_D-V_D relationships: Non Saturated and Saturated region	L9	T1-Ch2, T2-Ch2, T3-Ch2	
9	MOS Transistor Threshold voltage	Aspects of MOS transistor: Threshold voltage (V_T), gm, gds, figure of merit (W_0) Transconductance gm and output conductance gds figure of merit W_0	L10	T1-Ch2, T3-Ch2	
10	Pass transistor NMOS inverter	Pass transistor NMOS inverter	L11	T1-Ch2, T2-Ch2, T3-Ch2	
	Various Pull-ups	Pull-up to pull-down ratio for an NMOS INV driven by another NMOS inverter	L12	T1-Ch2, T2-Ch2, T3-Ch2	
		Pull-up to pull-down ratio for an NMOS inverter driven through one or more pass transistor, Alternate forms of pull-ups, Load R_L, NMOS depletion mode transistor pull-up, NMOS Enhancement and	L13	T1-Ch2, T2-Ch2, R1-Ch7	

		Complementary transistor Pull up			
11	CMOS inverter analysis and design	CMOS inverter analysis and design,NMOS transistor Circuit model	L14	T1-Ch2, T2-Ch2, T3-Ch7, R1-Ch7	
12	BiCMOS inverters	Characteristics of NPN Bipolar transistor and BICMOS Inv Comparative Aspects of key parameters of CMOS & BJT Latch up in BiCMOS	L15	T1-Ch2, T2-Ch2, T3-Ch2, R1-Ch8	
13	Latch up in CMOS Circuits	Latch up circuit model, Latch up circuit for N well Process			
UNIT III : VLSI CIRCUIT DESIGN PROCESSES					
14	VLSI Design Flow, MOS layers	VLSI design flow, Layers of abstraction Illustration of design process, MOS layers	L16	T1-Ch3, T2-Ch3, T3-Ch1, R2-Ch2	
15	Stick diagram	Introduction to Stick diagram, Problems	L17	T1-Ch3, T2-Ch3, T3-Ch1, R2-Ch2	
16	Design rules and layouts	NMOS design style CMOS design style	L18	T1-Ch3, T2-Ch3, T3-Ch1,	
		Design rules and layout lambda based design rules General observations of the design rules	L19	T1-Ch3, T2-Ch4, T3-Ch3, R2-Ch2	
17	2λm CMOS Design rules for wires, Contacts and Transistors layout diagrams for NMOS CMOS inverter and gates	2λm double metal double poly CMOS/BiCMOS rules Layout diagrams for NMOS inverter CMOS inverter and gates	L20-21	T1-Ch3, T2-Ch4, T3-Ch3, R2-Ch2	

18	Scaling of MOS circuits	Scaling models and scaling factors Scaling factors for device parameters	L22	T1-Ch5, T2-Ch4, T3-Ch4, R2-Ch2	
UNIT IV: GATE LEVEL DESIGN					
19	Logic gates and other complex gates	CMOS implementation and Layouts of: NAND, NOR, AND, OR, NOT and EX-OR gates	L24-25	T1-Ch6, T2-Ch5, R2-Ch3	
20	Switch logic, Alternate gate circuits	Switch logic Alternate gate circuits Pseudo NMOS logic	L26	T1-Ch6, T2-Ch5, R2-Ch3	
		DCVS logic Domino logic	L27	T1-Ch6, T2-Ch5, R2-Ch3	
21	Time delays, Driving Large Capacitive loads	Area capacitance of layer standard unit of capacitance, Calculations of Delay unit(λ) Methodology for drive large capacitive loads	L28	T1-Ch4, T2-Ch5, T3-Ch4, R2-Ch4	
22	Wiring Capacitance, Fan-in, Fan-out, Choice of Layers	Wiring Capacitance, Fan-in, Fan-out, Choice of Layers	L29	T1-Ch4, T2-Ch5, T3-Ch4, R2-Ch4	
UNIT V: DATA PATH SUBSYSTEM DESIGN					
23	Shifters	Combinational shifters	L30	T1-Ch8, T2-Ch7, T3-Ch8, R1-Ch11, R2-Ch6	
24	Adders	Full adder parallel adder serial adder Carry-save addition Transmission –gate adder	L31		

		Carry look-ahead adder Carry-select adder Conditional –sum adder Very wide adder	L32	T1-Ch8, T2-Ch7, T3-Ch8, R1-Ch12, R2-Ch6	
25	ALUs, Multipliers	Boolean operations-ALUs, Multiplication Array multiplication Radix-n multiplication Wallace tree multiplication Serial multiplication	L33	T1-Ch8, T2-Ch7, T3-Ch8, R1-Ch12, R2-Ch6	`
26	Parity generators, Comparators	Parity generators, Comparators	L34	T1-Ch8, T2-Ch7, T3-Ch8, R1-Ch12, R2-Ch6	
27	Zero/one detectors, Counters	Zero/one detectors Binary counters: Asynchronous counters Synchronous counters	L35		
UNIT VI: ARRAY SUBSYSTEMS					
28	SRAM	SRAM – Memory cell Read/Write operation	L36	T1-Ch9, T2-Ch7 T3-Ch9, R2-Ch6	
		Decoders, Bit line conditioning and Column circuitry	L37		
		Multi-ported SRAM and Registers files	L38		
		Large SRAMs	L39		
29	DRAM, ROM	Sub array architectures Column Circuitry	L40	T2-Ch7, T3-Ch9, R2-Ch6	
		Programmable ROMs, NAND ROMs	L41		

30	Serial Access Memories	Shift Registers	L42	T3-Ch9	
31	Content Addressable Memory	Queues (FIFO, LIFO)	L43		
		Content Addressable memory	L44		
UNIT VII: SEMICONDUCTOR INTEGRATED CIRCUIT DESIGN					
32	PLAs, FPGAs, CPLDs	Introduction to Programmable Logic arrays, Field programmable gated arrays, Complex programmable logic devices	L45-46	T1-Apendix-C, T2-Ch6, R1-Ch13, R2-Ch6	
33	Standard cells	Standard –cell based ASICs	L47		
34	Programmable Array Logic	Logic functions Implementation using PLAs	L 48-49	T1-Apendix-C, T2-Ch6 R1-Ch13	
35	Design approach	Design approach for different target devices	L50	T2-Ch6, T3-Ch10	
36	Parameters influencing Low Power Design	Approach for Low power design	L51	T2-Ch6, T3-Ch6, R2-Ch3	
UNIT VIII: CMOS TESTING					
37	CMOS Testing, Need for testing	Functionality Test Manufacturing Test	L52	T1-Ch10, T2-Ch9, T3-Ch12, R2-Ch10	
38	Test principles	Fault models Observability and controllability Fault coverage ATPG	L53	T1-Ch10, T2-Ch9, T3-Ch12, R2-Ch10	
		Delay fault testing Statistical fault analysis etc.	L54	T1-Ch10, T2-Ch9, T3-Ch12, R2-Ch10	
39	Design strategies for test	Design for testability Adhoc Testing Scan based test techniques	L55	T1-Ch10, T2-Ch9, T3-Ch12, R2-Ch10	

		Self test techniques IDDQ testing	L56	T1-Ch10, T2-Ch9, T3-Ch12, R2-Ch10	
40	Chip level test techniques	Regular logic arrays Memories, Random logic	L57	T1-Ch10, T2-Ch9, T3-Ch12, R2-Ch10	
41	System level test techniques	Boundary scan, The Test Access Port (TAP)	L58	T1-Ch10, T2-Ch9, T3-Ch12, R2-Ch10	
42	Layout design for improved testability	Layout design for improved testability	L59	T1-Ch10, T2-Ch9, T3-Ch12, R2-Ch10	

7.4.11 STUDENT SEMINAR TOPICS

1. "3 D Circuits", C.Y Kuo, C.J.Shihond and K.Chakrabarty, IEEE Transcations on VLSI System, Vol.22,No. 03,Page No. 665,Mar 2014.
2. "Sequential Circuits using Carbon Nano tubes", Journal of VLSI Design Tools & Tech., Sep-Dec 2013,STM Journal.
3. "Fault tolerant design of digital system", Fault tolerant and fault testable hardware design, P.K.Lal.
4. "Fabrication of CMOS using Silicon on insulator", Principles of CMOS VLSI Design,Neil Weste, and Eshraghian, Pearson Education, 1999
5. "Over view on Programmable Logic Devices" ,VLSI Designing K. Lal Kishore, VSV Prabhakar IK International, 2009.

7.4.12 QUESTION BANK

UNIT – I

1. Explain the fabrication of a CMOS transistor. **(Nov 13)**

2. With neat sketches explain how npn transistor is fabricated in Bipolar process. **(Nov/Dec 13, May 09,Sep 08, 06)**

3. With neat diagrams, explain the different steps in p-well fabrication of CMOS transistors. **(Nov 12)**

4. i.Give the steps of nMOS fabrication along with neat diagrams.
   ii.What are the thermal apsects of processing nMOS and CMOS devices?

iii.Draw a twin tub structure and explain. **(Nov 12)**

5. How Integrated Passive Components are fabricated in ICs? Explain.**(Jan 11,May 09)**

6. Explain about oxidation, Diffusion and Ion Implementation Processes of I C Fabrication. **(Jan 11)**

7. i.With the help of neat sketches, explain about the fabrication sequence of I.C.
   ii.Using necessary sketches, explain about photolithography process, in semi conductor device manufacture. **(Jan 11 May 09,08, 07, Sep 06)**

8. i.Clearly explain the diffusion process in IC fabrication.
   ii.Clearly explain various diffusion effects in silicon with emphasis on VLSI application. **(May 09,Sep 07)**

9. Explain the MOS Transistor operation with the help of neat sketches in the following modes
   i. Enhancement mode
   ii. Depletion mode **(May 09)**

10. i. With neat sketches explain the NMOS and PMOS fabrication procedure.
    ii. Draw the cross sectional view of CMOS P - Well inverter. **(May 09)**

11. i.With neat sketches explain automatic diffusion mechanism
    ii.Explain clearly about different types of packing methods used in IC fabrication **(Sep 08)**

12. Explain about the following two oxidation methods
    i. High pressure oxidation
    ii. Plasma oxidation **(Sep 08, May 07)**

13. i. With neat sketches explain CMOS fabrication using n-well process.
    ii. Explain how capacitors are fabricated in CMOS process. **(Sep 08,07)**

14. Mention different growth technologies of the thin oxides and explain about any one technique. **(Sep 08)**

15. i. Mention the properties of the twin oxide.
    ii. Clearly explain about ION implantation step in IC fabrication

16. With neat sketches explain the electron lithography process. **(May 08, Sep, May 06, May 05)**

17. Compare between CMOS and bipolar technologies. **(May 08, 05)**

18. i. What are the steps involved in the n MOS fabrication - Explain with neat sketches

ii. In what way pMOS fabrication is different from nMOS fabrication? **(May 08, Nov 03)**

19. i. What is Moore's Law? Explain its relevance with respect to evolution of IC technology.
ii. What is the size of Silicon wafer currently used for the manufacture of ICS?
iii. What is the current commercial device feature size? **(May 08, 03)**

20. With neat sketches explain how Diodes and Resistors are fabricated in Bipolar process. **(May 08, Sep 07)**

21 i. With neat sketches explain how resistors and capacitors are fabricated in p-well process.
ii. With neat sketches explain how resistors and capacitors are fabricated in n-well process. **(May 08, Sep, May 07)**

22. Explain the following
i. Thermal oxidation technique.
ii. Kinetics of thermal oxidation. **(May 08)**

23. Explain the following
i. Double metal MOS process rules.
ii. Desing rules for P-well CMOS process **(May 08)**

24. With neat sketches explain CMOS fabrication using Twin - Tub process. **(May 08)**

25.

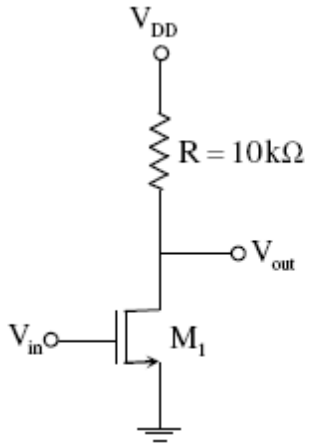

For the MOSFET M1 shown in the figure, assume W/L = 2, VDD = 2.0 V, Cox = 100μA/V and V_{TH} = 0.5 V. The transistor M1 switches from saturation region to linear region when Vin (in Volts) is_____. **(GATE 2014)**

2. In CMOS technology, shallow P-well or N-well regions can be formed using **(GATE 2014)**
(A) low pressure chemical vapour deposition
(B) low energy sputtering
(C) low temperature dry oxidation
(D) low energy ion-implantation

3.

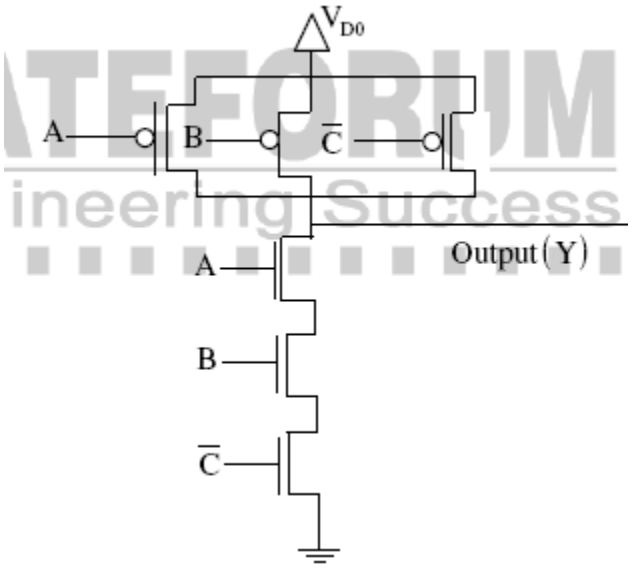

The output (Y) of the circuit shown in the figure is **(GATE 2014)**
(A) A + B+ C

(B) A + B . C + A .C
(C) A + B+ C
(D) A . B . C

4. In MOSFET fabrication, the channel length is defined during the process of
(GATE 2014)
(A) Isolation oxide growth
(B) Channel stop implantation
(C) Poly-silicon gate patterning
(D) Lithography step leading to the contact pads

5. In IC technology, dry oxidation (using dry oxygen) as compared to wet oxidation(using steam or water vapor) produces **(GATE2013)**
(A) superior quality oxide with a higher growth rate
(B) inferior quality oxide with a higher growth rate
(C) inferior quality oxide with a lower growth rate
(D) superior quality oxide with a lower growth rate

6. In a MOSFET operating in the saturation region, the channel length modulation effect causes **(GATE2013)**
(A) an increase in the gate-source capacitance
(B) a decrease in the Transconductance
(C) a decrease in the unity-gain cutoff frequency
(D) a decrease in the output resistance

7.

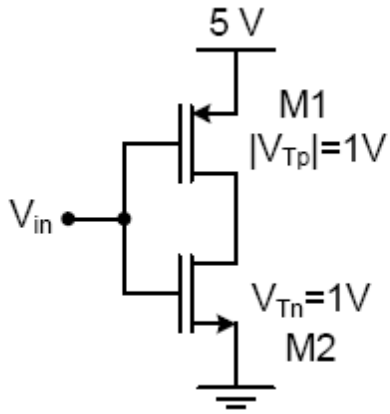

I n the CMOS circuit shown, electron and hole mobilities are equal, and M1 and M2 are equallysized. The device M1 is in the linear region if

(GATE 2012)

(A) Vin < 1.875 V
(B) 1.875 V < Vin < 3.125 V
(C) Vin > 3.125 V
(D) 0 < Vin < 5 V

8.

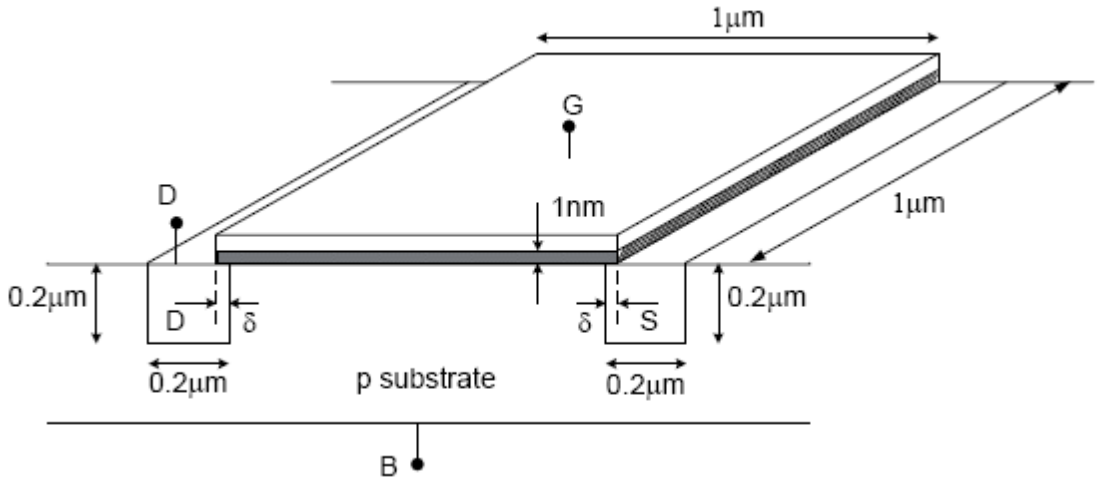

In the three dimensional view of a silicon n-channel MOS transistor shown below, δ = 20 nm. The transistor is of width 1 m. The depletion width formed at every p-n junction is 10 nm. The relative permittivity of Si and SiO2, respectively, are 11.7 and 3.9, and ε_0 = 8.9 * 10^{-12} F/m. **(GATE2012)**

i.The gate-source overlap capacitance is approximately
(A) 0.7 pF (B) 0.7 pF (C) 0.35 pF (D) 0.24 pF

ii. The source-body junction capacitance is approximately
(A) 2 pF (B) 7 pF (C) 2 pF (D) 7 pF

9. Thin gate oxide in a CMOS process in preferably grown using **(GATE 2010)**

(A) wet oxidation (B) dry oxidation
(C) epitaxial deposition (D) ion implantation

UNIT – II

1. Derive the equation for the drain current of a NMOS transistor. **(May 13)**

2 i. Derive the expression for the threshold voltage of MOSFET.
ii. Explain the latch-up phenomenon in CMOS circuits and the methods by which that can be eliminated.
(Nov/Dec 12)

3. i. What is meant by figure of Merit of a transistor? Derive the figure of merit of MOS transistor.
ii. Give a comparison between CMOS and Bipolar transistor with respect to their**(May 12)**

4. Draw the circuit for NMOS inverter and explain its operation. **(Jan 11)**

5. Draw the circuits for n-MOS, p-MOS and C-MOS Inverter and explain about their operation and compare them. **(Jan 11)**

6. Explain about the following terms, using necessary theoretical equations, pertaining to MOSFETs.
i. Threshold voltage V_{Th} and its effect on MOSFET current Equations
ii. Body effect parameter. **(Jan 11, Sep, May 08, Sep, May 07))**

7. i. Draw an n MOS transistor model indicating all parameters.
ii. Draw the circuit diagram of a Bi CMOS inverter with no static current.
iii. What is latch up incase of CMOS circuits? Explain with relevant diagrams. How latch up problem can be overcome? **(May 09, 08, 04)**

8. i. Explain the operation of BiCMOS inverter? Clearly specify its characteritics.
ii. Explain how the BiCMOS inverter performance can be improved. **(May 09,08)**

9. i. With neat sketches explain the drain characteristics of an n-channel enhancement MOSFET.

ii. An-MOS Transistor is operated in the Active region with the following parameters V_{GS} = 3.9V; V_{tn} = *1V; W/L* = 100; μ*nCox* = 90 μ*A/V*^{2}
Find its drain current and drain source resistance. **(May 09,Sep 07)**

10. i. What are the different forms of pull ups?
ii. Determine the pull up to pull down ratio of an n MOS inverter driven by another n MOS transistor.
(May 09, 04)

11. i.Explain with neat sketches the Drain and Transfer characteristics of n-channel enhancement MOSFET.
ii. With neat sketches explain the transfer characteristics of a CMOS inverter. **(May 09)**

12. i. Derive an equation for Tran conductance of an n channel enhancement MOSFET operating in active region.
ii. A PMOS transistor is operated in triode region with the following parameters. V_{GS}=- 4.5V, V_{tp}= -1V; V_{DS}=-2.2 V, (W/L) =95, $\mu_n C_{ox}$ =95 A/V ^{2}. Find its drain current and drain source resistance.**(May 09)**

13. i. With neat sketches explain the formation of the inversion layer in P-channel Enhancement MOSFET.
ii. An NMOS Transistors is operated in the triode region with the following parameters VGS = 4V; Vtn = 1V; VDS = 2V ; W/L = 100; μnCox = 90 A/V ^{2} Find its drain current and drain source resistance.
(May 09)

14. i. Explain nMOS inverter and latch up in CMOS circuits.
ii. Draw the nMOS transistor circuit model and explain various components of the model. **(May 08)**

15. i. Explain various regions of CMOS inverter transfer characteristics.
ii. For a CMOS inverter, calculate the shift in the transfer characteristic curve β_n / β_p when ratio is varied from 1/1 to 10/1 **(May 08)**

UNIT – III

1. i. Explain the VLSI Design flow.
ii. What is a stick diagram? Draw the stick diagram of a three input CMOS NAND gate. **(Nov 13)**

2. i. What are lambda based design rules? Explain design rules for wires and MOS transistors.
ii. Explain difference between stick diagram and Layout. Draw layout of two input XOR logic by showing all the layers. **(Nov/Dec 13)**

3. i. Explain the color code used for drawing stick diagram for NMOS and PMOS designs.

ii. What are the different types of contact cuts made during the fabrication of an IC?
iii. Draw the stick diagram for CMOS inverter. **(Nov/Dec 12)**

4 i. Explain Lambda -based design rules with neat figures.
ii. Draw a stick diagram and mask layout of 8:1 nMOS inverter circuit. Both Input and output points should be Poly silicon layer. **(May 12)**

5. i. Explain about rules for drawing Stick's Diagram.
ii. Draw the circuit for 2-input NAND gate and draw the layout diagram for the same, giving explanation.
(Jan 11)

6. i. Explain about the Stick notation and rules for Stick Diagram.
ii. Draw the circuit for 2-input NOR gate and its Stick Diagram, giving explanations.
(Jan 11)

7. Explain about the notations used to draw the stick diagram. Draw the Stick's diagram for NMOS Inverter give brief explanation. **(Jan 11)**

8 i. What is stick diagram? Draw the stick diagram and layout for a CMOS inverter.
ii. What are the effects of scaling on Vt?
iii. What are design rules? Why is metal-metal spacing larger than poly-poly spacing.
(May 09, 08)

9. Design a stick diagram for the PMOS logic shown below Y=(AB + CD)' **(May 09, 08)**

10.

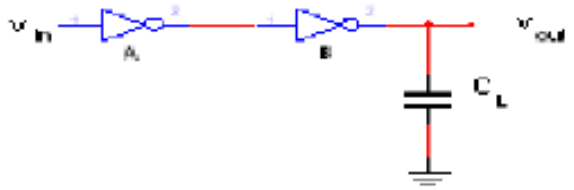

Figure 1:

Two nMOS inverters are cascaded to drive a capacitive load C_L=14Cg .Calculate the pair delay Vin to Vout in terms of for the given data. **Inverter -A:** $L_{P.U}$= 12 , $W_{P.U}$ = 4 , $L_{P.d}$ = 1, $W_{P.d}$ = 1 , **Inverter -B**: $L_{P.U}$= 4 , $W_{P.U}$ = 4 , $L_{P.d}$ = 2 , $W_{P.d}$ = 8.
(May 09,06)

11. Design stick diagram and layout for two input CMOS NAND gate indicating all the regions & layers.
(May 09)

12. i. Discuss design rule for wires (orbit 2μ CMOS).
ii. Discuss the transistor related design rule (orbit 2 μ CMOS). **(May 09)**

13. Design a stick diagram for CMOS -Ex-OR gate. **(May 09)**

14. Design a layout diagram for the CMOS logic shown below. Y=(A+B+C)' **(May 09)**

15. Design a layout diagram for the NMOS logic shown below Y= [(A+B)C]' **(Sep,May 08)**

16. What is a stick diagram and explain about different symbols used for components in stick diagram. **(Sep 08, May 07)**

17. Design a layout diagram for pMOS inverter **(Sep 08)**

18. Design a layout diagram for two input CMOS NOR gate. **(Sep, May 08, May 07)**

19. Design a stick diagram for n-MOS Ex-OR gate. **(Sep 08, Sep, May 07)**

20. Design a stick diagram for two input p-MOS NAND and NOR gates. **(Sep 08, 06, May 07)**

21. Design a layout diagram for CMOS inverter. **(May 08, Sep, May 07)**

22. Design a stick diagram for two input n-MOS NAND and NOR gates. **(May 08, 06)**

23. Draw the stick diagram and a translated mask layout for nMOS inverter circuit.**(May 08)**

24. Draw the stick diagram and mask layout for a CMOS two input NOR gate and stick diagram of two input NAND gate. **(May 08)**

UNIT IV

1. What is the problem encountered by VLSI circuits in driving large capacitive Loads? Suggest and explain two solutions to overcome the problem. **(Nov 13)**

2. i. Implement the function $F = ab + c(a+b)$ using CMOS logic.
   ii. What is the effect of delay on driving large capacitive loads?
   iii. Define Logical Effort. Obtain the logical effort of three input NOR gate **(Nov/Dec 13)**

3. i. What are the issues that happen when large capacitive loads are to be driven? How they are overcome?
   ii. Derive the expression for CMOS inverter rise time and fall time **(Nov/Dec 12,May 09)**

4. i. Draw the logic circuit for Inverter with a transmission gate to provide tri-state output, and explain the same.
   ii. Explain about Pass Transistor Logic, with examples. **(Jan 11)**

5. i. Derive the expressions for Rise-Time R and fall time f in the case of CMOS Inverter.
   ii. Express the Area capacitance in terms of standard capacitance units. **(Jan 11)**

6. Explain about Gate level verification and timing Reports pertaining to VLSI Design. **(Jan 11)**

7. Explain clearly about different parasitic capacitances of an n MOS transistor.**(May09, 05)**

8. Describe the following briefly
   i. Cascaded inverters as drivers.
   ii. Super buffers.
   iii. BiCMOS drivers. **(May 09)**

9.

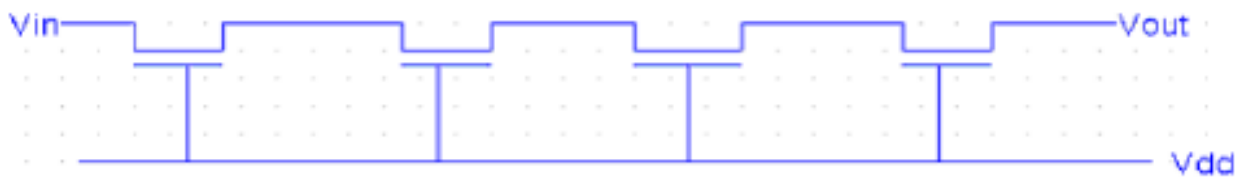

i. Determine an equation for the propagation delay from input to output of the pass transistor chain shown in figure 4a with the help of its equivalent circuit

   ii. What are super Buffers? **(May 09)**

10. i. Explain clocked CMOS logic, domino logic and n-p CMOS logic.
    ii.In gate logic, compare the geometry aspects between two -input NMOS NAND and CMOS NAND gates. **(May 09)**

11. Calculate the gate capacitance value of 1.2 μ Technology minimum sized transistor with gate to cannel capacitance value is16 x 10^{-4}pF/pm^2. **(May 09)**

12.

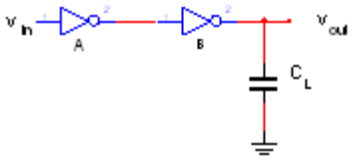

Two n MOS inverters are cascaded to drive a capacitive load CL=16Cg as shown in figure. Calculate the pair delay Vin to Vout in terms of T for the given data. **(May 09, 08, 07)**

    Inverter - A

    $L_{P.U} = 16\lambda,\ W_{P.U} = 2\lambda,\ L_{P.d} = 2\lambda,\ W_{P.d} = 2\lambda,$

    Inverter – B

    $L_{P.U} = 2\lambda,\ W_{P.U} = 2\lambda,\ L_{P.d} = 2\lambda,\ W_{P.d} = 8\lambda$

13.

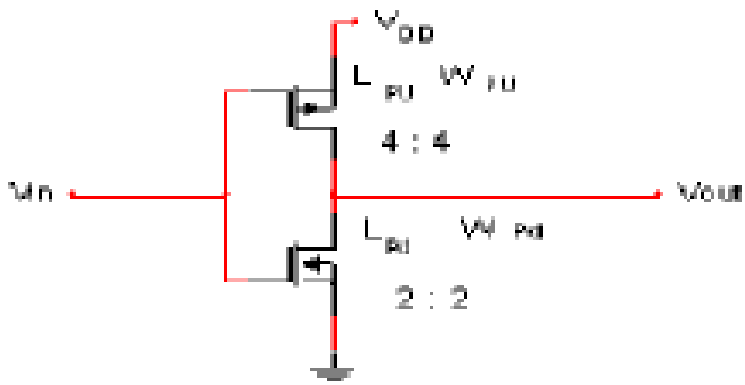

Figure 1:

Calculate on resistance of the circuit shown in Figure 1 from VDD to GND. If n-channel sheet resistance Rsn = 10^4 per square and p-channel sheet resistance Rsp = 3.5×10^4 per square. **(May 09, 08, 07)**

14.

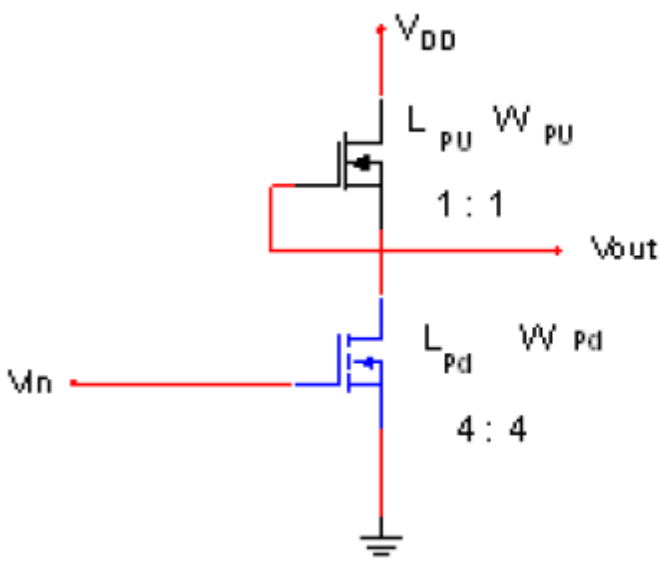

Calculate ON resistance from V_{DD} to GND for the given inverter circuit shown in figure, If n-channel sheet resistance is 10^4ohm per square **(Sep 08, 06)**

15.

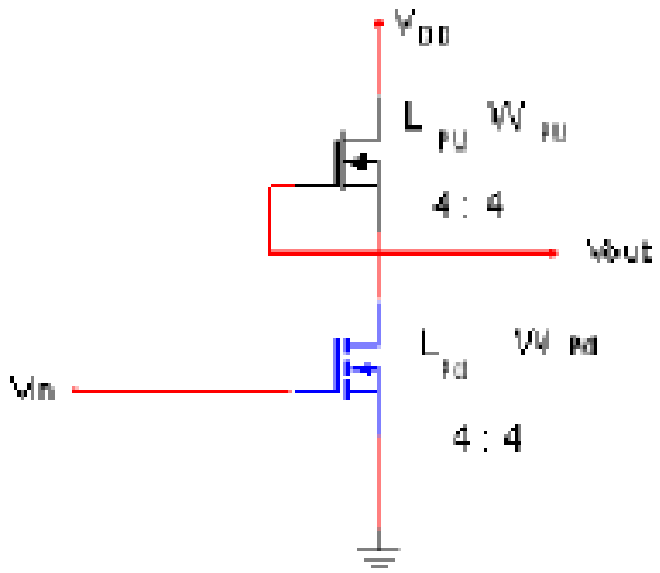

Calculate on resistance of the circuit shown in Figure 1 from VDD to GND. If n- channel sheet resistance Rsn = 10 4 per square and p-channel sheet resistance Rsp = 1.5×10^4 per square. **(Sep 08, 06)**

16. Explain the delay calculation procedure for CMOS inverter. **(May 08, 05)**

17. Describe three sources of wiring capacitances. Explain the effect of wiring capacitance on the performance of a VLSI circuit. **(May 08)**

18. i. Define and explain the following
    a. Sheet resistance concept applied to MOS transistors and inverters.
    b. Standard unit of capacitance.
    ii. Explain the requirement and functioning of a delay unit. **(May 08)**

19. i. Explain the concept of sheet resistance and apply it to compute the ON resistance (VDD to GND) of an NMOS inverter having pull up to pull down ration of 4:1 , If n channel resistance is $R_{sn}=10^4$per square.
    ii. Calculate the gate capacitance value is . **(May 08)**

20. Calculate the rise time and fall time of the CMOS inverter (W/L)n=6 and (W/L)p=8, , V_{DD}=3.3V. Total output capacitance=150fF **(May 08)**

UNIT - V

1. Design and explain the working of the following circuits using CMOS transistors **(Nov 13)**
   i. 2 bit counter
   ii. zero cross detector

2. i. Implement Full Adder using transmission gate logic. **(Nov/Dec 13)**

ii. Draw and explain parity generator block diagram and stick diagram.

3. With neat circuit diagram, explain the operation of
   i. Carry look ahead adder
   ii. Barrel shifter. **(Nov/Dec 12)**

4. i. Design a parity generator by first designing one bit cell.
   ii. What is two phase clocking? How does it help in designing sequential circuits?**(May 12)**

5. i. Set out the mask layout for a 4 way MUX using transmission gate switches.
   ii. Use the above design as a block and draw a 4 bit shift Left/ Right shifter sub system. **(May 12)**

6 Implement ALU functions with Adder. **(May 12)**

7. What are the circuit design considerations in the case of static adder circuits. **(Jan 11)**

8 i. Explain about bit sliced Data path organization. What is the significance of Data paths in digital processors?
   ii. Give the Truth Table for full adder and explain its Boolean expression. **(Jan 11)**

9. Draw the circuit for Transmission -gate-based full adder with sum and carry delays of same value and explain its working. **(Jan 11)**

10. Explain briefly the CMOS system design based on the data path operators, memory elements, control structures and I/O cells with suitable examples. **(May 09)**

11. Explain how a Booth recoded multiplier reduces the number of adders. **(May 09)**

12. i. Design a magnitude comparator based on the data path operators.
    ii. Draw the Schematic and mask layout of array adder used in Booth Multiplier and explain the principle of multiplication in Booth Multiplier. **(May 09)**

13. i. Explain the CMOS system design based on the data path operators with a suitable example.
    ii. Draw and explain the basic Memory- chip architecture. **(May 09,08)**

14. i. Draw the schematic for tiny XOR gate and explain its operation.
    ii. Draw the circuit diagram for 4-by-4 barrel shifter using complementary transmission gates and explain its shifting operation. **(May 08)**

UNIT –VI

1. i. Explain the working of a SRAM cell.
   ii. Explain the working principle of content addressable memory. **(Nov 13)**

2. With relevant circuit diagram, explain the operation of
   i. DRAM cell
   ii. Content Addressable Memory **(Nov/Dec 12)**

3. i. Draw the circuit for 4 transistor SRAM and explain its working.
   ii. Draw the one cell dynamic RAM circuit and explain its working. **(Jan 11)**

4. i. Explain the principle of Gate Arrays.
   ii. With the help of sketches explain how NAND gate can be realized using CMOS gate Arrays. **(Jan 11)**

5. How many ROM bits are required to build a 16-bit adder/subtractor with mode control, carry input, carry output and two's complement overflow output. Show the block schematic with all inputs and outputs? **(Jan 10, Mar 06, Nov 05)**

6. Design an 8x4 diode ROM using 74x138 for the following data starting from the first location? B,2,4,F,A,D,F,E **(Jan 10, Nov 05)**

7. Draw the internal structure of synchronous SRAM and explain the operation? **(Nov 09, Mar 06, May 05)**

8. Explain how a 4×4 binary multiplier can be designed using 256x8 ROM. **(Nov 09, 08)**

9. i. How many number of address lines are required to access all the locations of a 256K x 8 memory? What is the data word size stored in this memory?
   ii. What are synchronous SRAMs? Describe how synchronous operations are performed in SSRAM with the help of its internal block diagram showing the inputs and outputs. **(Nov 09)**

10. With the help of internal structure of a small SRAM and its timing diagram, describe Read and write operations performed in the SRAM. **(Nov 09)**

11. i. Build a layout for a 32K x 8 ROM using suitable basic building blocks, like, decoders and multiplexers.
    ii. Discuss the concept along with the merits of two-dimensional decoding for a Read Only Memory. **(Nov 09)**

12. i. With the help of internal structure and timing diagram of a typical ROM with active low chip select and output enable signals, describe timing criteria of a ROM to be configured either in normal or power down modes.
    ii. List out the advantages and disadvantages of Read only memories based on combinational circuit design. **(Nov 09)**

13. i. Draw and explain the internal structure of synchronous SRAM

ii. Explain the design procedure of 4x4 binary multiplexer using 256 x 8 ROM **(Nov 09)**

14. i. Discuss how PROM, EPROM and EEPROM technologies differ from each other?
ii. With the help of timing waveforms, explain read and write operations of SRAM. **(Nov 08)**

15. Realize the logic function performed by 74×381 with ROM. **(Nov 08)**

16.i. How many ROM bits are required to build a 16-bit adder/subtractor with mode control, carry input, carry output and twos complement overflow output? Show the block schematic with all inputs and outputs?
ii. Design an 8×4 diode ROM using 74X138 for the following data starting from the first location **(Nov 08)**

17.i. Design an 8x4 diode ROM using 74x138 for the following data starting from the first location? 1,4,9,B,A,0,F,C **(Feb 08, Nov 07Mar 06)**
ii. Draw the internal structure of synchronous SRAM and explain its operation? **(Feb 08,07,Nov 07,04)**

18. Design an 8x8 diode ROM using 74x 138 for the following data starting from the first location.
11, 22, 33, *FF, DD,CC,* 01, *7E* **(Feb 08)**

19. Realize the logic function performed by 74x381 with ROM? **(Feb 08, 07, Nov 06, Mar 06)**

20. Explain the internal structure of 64K x 1 DRAM? With the help of timing waveforms discuss DRAM access? **(Feb 08,07, Nov 07,06, 05 Mar 06, Nov 05, May 05)**

21. With the help of timing waveforms, explain read and write operations of static SRAM? **(Feb 08, Nov 07, 06, 04)**

22. Explain the necessity of two dimensional decoding mechanism in memories? Draw MOS transistor memory cell in ROM and explain the operation? **(Feb 08, Nov07, 04)**

UNIT –VII

1. i. Explain the parameters affecting the power dissipation of a circuit
ii. Write short notes on CPLDs. **(Nov 13)**

2. i. What is FPGA? Draw and explain basic structure of FPGA.
ii. Implement the following functions using PAL **(Nov/Dec 13)**

$f(a,b,c,d) = ab + bc$
$f(a,b,c,d) = ab + cd$
$f(a,b,c,d) = ba + cd$

3. i. Differentiate between PROM, PAL and PLA.
   ii. Implement a 3 bit synchronous counter using PAL. **(Nov/Dec 12)**

4. Write a short note on
   i. Hardware / Software co design.
   ii. Timing analysis in chip design flow. **(May 12)**

5. Using block diagrams and schematics explain about Configurable Logic Blocks(CLBs). **(Jan 11)**

6. Explain about the principle, operation, salient features and applications of FPGAs **(Jan 11)**

7. With neat sketch clearly explain the architecture of a PAL. **(May 09,Sep, May 08, 06, 05)**

8. i. What are the advantages and disadvantages of the reconfiguration.
   ii. Mention different advantages of Anti fuse Technology. **(May 09, Sep 08, 06)**

9. i. What are the characteristics of 22V10 PAL CMOS device and draw its I/O structure.
   ii. Explain any one chip architecture that used the anti fuse and give its advantages. **(May 09,08)**

10. i. Draw and explain the FPGA chip architecture.
    ii. Draw and explain the AND/NOR representation of PLA **(May 09)**

11. i. Draw the typical architecture of PAL and explain the operation of it.
    ii. What is CPLD? Draw its basic structure and give its applications. **(May 09)**

12. Write briefly about:
    i. Channelled gate arrays
    ii. Channelless gate arrays with neat sketches. **(May 09)**

13. i. Explain the methods of programming of PAL CMOS device.
    ii. Draw and explain the architecture of an FPGA . **(May 09, 08)**

14. Implement Full-adder circuit using PAL. **(May 09, 08)**

15. What are the different inputs that are provided to the place and route tool and explain the significance of each input **(Sep 08)**

16. Clearly explain each step of high level design flow of an ASIC. **(Sep 07,08, May 07)**

17. Explain the following process in the ASIC design flow. **(May 08, Sep 07)**
    i. Functional gate level verification.
    ii. Static timing analysis

18. i. Draw the typical standard-cell structure showing low-power cell and explain it.
    ii. Sketch a diagram for two input XOR using PLA and explain its operation with the help of truth table.

(May 08)

19. i. Explain the function of 4:1 Mux in PAL CMOS device with the help of I/O structure.
    ii. Explain how the pass transistors are used to connect wire segments for the purpose of FPGA programming.

(May 08)

20. Clearly discus about the following FPGA Technology
    i. Anti fuse Technology
    ii. Static RAM Technology **(May 08)**

UNIT VIII

1. Discuss a technique of testing a VLSI circuit under these levels **(Nov 13)**
   i. system level
   ii. chip level

2.i. What are the different types of faults that occur in manufacturing of chips? Explain with an example.
   ii. What is BILBO? Draw the logic diagram of BILBO and explain its operation in different modes. **(Nov/Dec 13)**

3. i. Explain the need for testing.
   ii. Discuss any two system techniques used for system level testing. **(Nov/Dec 12)**

4 i. Explain about:
   i.. Diagnostic Test
   ii. Functional Test
   iii. Parametric Test.
   ii. Explain about Design strategies for Testing. **(Jan 11)**

5. Explain about static Timing and Post Layout Timing. **(Jan 11)**

6. i. What are the different categories of DFT techniques? Explain.
   ii. What is meant by signature analysis in Testing? Explain with an example. **(Jan 11)**

7. Write notes on any TWO

i. DGT
ii. BIST
iii. Boundary scan Testing. **(Jan 11)**

8. i. Draw the basic structure of parallel scan and explain how it reduces the long scan chains.
   ii. Draw the state diagram of TAP Controller and explain how it provides the control signals for test data and instruction register. **(May 09, 08)**

9. i. What is ATPG? Explain a method of generation of test vector
   ii. Explain the terms controllability, observability and fault coverage. **(May 09)**

10. i. Explain the gate level and function level of testing.
    ii. A sequential circuit with in? inputs and 'm' storage devices. To test this circuit how many test vectors are required.
    iii. What is sequential fault grading? Explain how it is analyzed. **(May 09)**

11. i. Define the term DFT and explain about it.
    ii. Explain any one test procedure to test sequential logic. **(May 09)**

12. i. Explain how an improved layout can be reduced faults in CMOS circuits.
    ii. Explain how a pseudo random sequence generator may be used to test a 16-bit data path. How the outputs would be collected and checked. **(May 08)**

13. i. Compare functionality test and manufacturing test.
    ii. What type of testing techniques are suitable for the following:
        a. Memories
        b. Random logic
        c. Data path.
    iii. How IDDQ testing is used to test the bridge faults? **(May 08)**

7.4.12 ASSIGNMENT QUESTIONS

UNIT I

1. Explain the MOS Transistor operation with the help of neat sketches in the following modes
   i. Enhancement mode
   ii. Depletion mode
2. With neat sketches explain the NMOS and PMOS fabrication procedure
3. Explain the fabrication of a CMOS transistor using N well, P well and twin tub .
4. With neat sketches explain how npn transistor is fabricated in Bipolar process.
5. Explain about oxidation, Diffusion and Ion Implementation Processes of I C Fabrication.

UNIT II

1. Derive a relationship between I_{ds} and $V_{ds}$of an NMOS transistor structure.

2. Explain the latch-up phenomenon in CMOS circuits and the methods by which that can be eliminated.
3. Draw the circuits for n-MOS, p-MOS and C-MOS Inverter and explain about their operation and compare them.
4. What are the different forms of pull ups?
5. Determine the pull up to pull down ratio of an n MOS inverter driven by another n MOS transistor.

UNIT III

1. Explain the VLSI Design flow.
2. Explain Lambda -based design rules with neat figures.
3. Explain difference between stick diagram and Layout. Draw layout of two input XOR logic by showing all the layers.
4. Draw a stick diagram and mask layout of 8:1 n MOS inverter circuit. Both Input and output points should be Poly silicon layer.
5. Design a layout diagram for the CMOS logic shown below. Y=(A+B+C)'

UNIT IV

1. Derive the expression for CMOS inverter rise time and fall time.
2. What is the problem encountered by VLSI circuits in driving large capacitive Loads? Suggest and explain two solutions to overcome the problem.
3. Describe the following briefly
   i. Cascaded inverters as drivers.
   ii. Super buffers.
   iii. Bi CMOS drivers
4. Explain clocked CMOS logic, domino logic and n-p CMOS logic.
5. i. Draw the logic circuit for Inverter with a transmission gate to provide tri-state output, and explain the same.
   ii. Explain about Pass Transistor Logic, with examples

UNIT V

1. Implement Full Adder using transmission gate logic.
2. Design a parity generator by first designing one bit cell.
3. What is two phase clocking? How does it help in designing sequential circuits.
4. Design and explain the working of the following circuits using CMOS transistors
   i. 2 bit counter
   ii. zero cross detector
5. With neat circuit diagram, explain the operation of
   i.Carry look ahead adder
   ii.Barrel shifter.

UNIT VI

1. Draw the circuit for 4 transistor SRAM and explain its working.
2. Draw the one cell dynamic RAM circuit and explain its working.
3. With relevant circuit diagram, explain the operation of Content Addressable Memory.
4. i. Discuss the concept along with the merits of two-dimensional decoding for a Read Only Memory
   ii. List out the advantages and disadvantages of Read only memories based on combinational circuit design
5. Design an 8×4 diode ROM using 74X138 for the following data starting from the first location.

UNIT VII

1. What is FPGA? Draw and explain basic structure of FPGA.
2. Implement the following functions using PAL
   $f(a,b,c,d) = ab + bc$
   $f(a,b,c,d) = ab + cd$
   $f(a,b,c,d) = ba + cd$
3. Write briefly about:
   i. Channelled gate arrays
   ii. Channelless gate arrays with neat sketches.
4. Clearly discus about the following FPGA Technology
   i.Anti fuse Technology
   ii.Static RAM Technology
5. i. What is CPLD? Draw its basic structure and give its applications
   ii Differentiate between PROM, PAL and PLA

UNIT VIII

1. Discuss few techniques for chip level testing.
2. What are the different types of faults that occur in manufacturing of chips? Explain with an example.
3. What is meant by signature analysis in Testing? Explain with an example.
4. Discuss any two system techniques used for system level testing.
5. i.Explain the need for testing
   ii Explain about Design strategies for Testing.